Clock Work #5

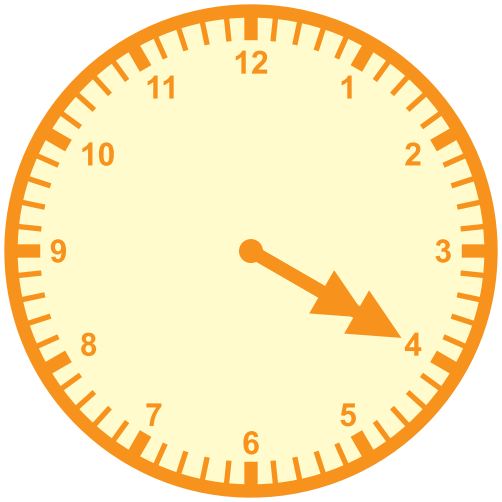

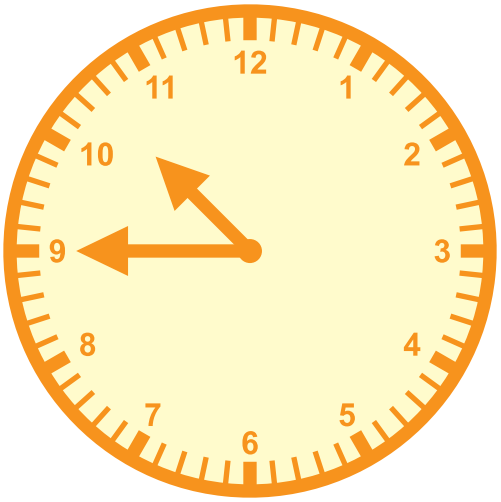

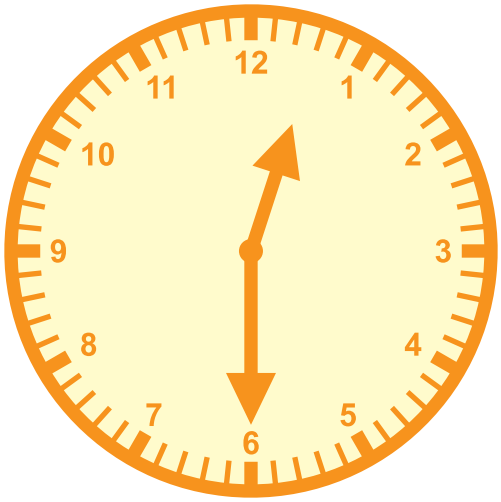

Write in the times shown on each clock below.

_____ _____ _____

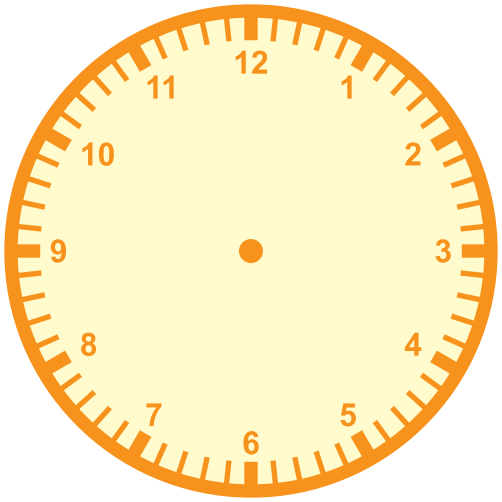

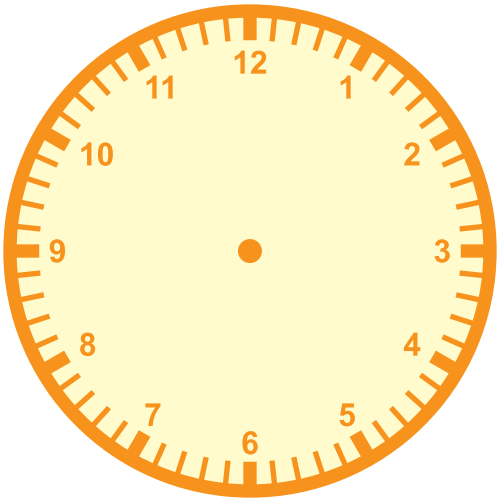

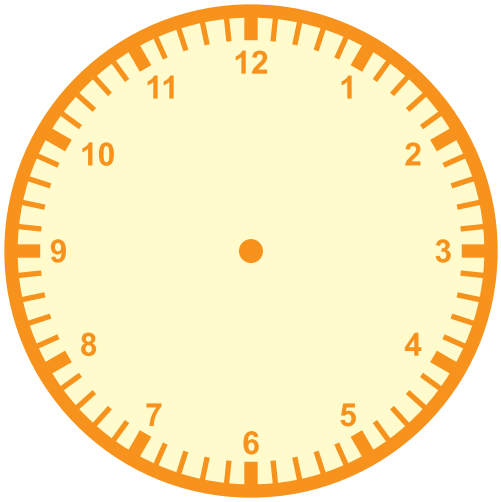

Draw the hands on each clock to show the times below.

1:55 **8:15** **5:40**

Created by : education.com
www.education.com/worksheets

Copyright 2012-2013 Education.com